Numération

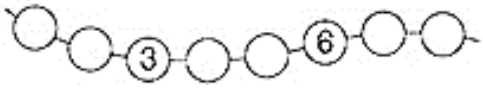

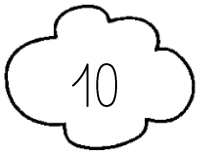

1-

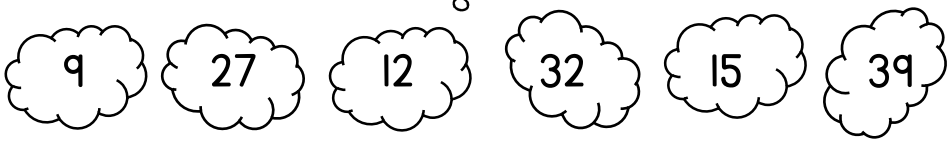

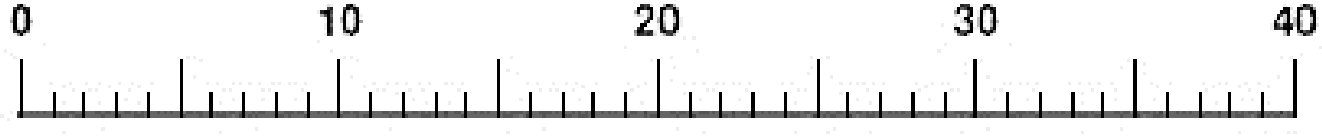

Relie les nombres au-dessus de leur graduation :

2-

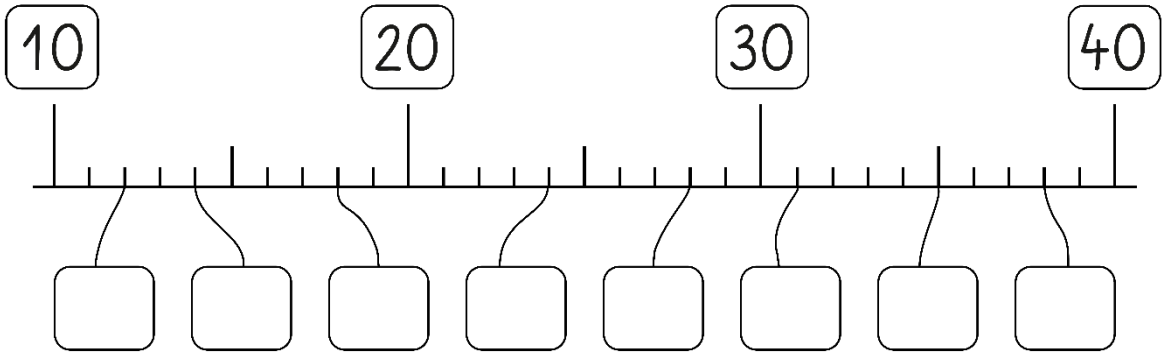

Ecris les nombres à leur emplacement sur la file numérique.

3- Complète ces colliers de nombres :

- 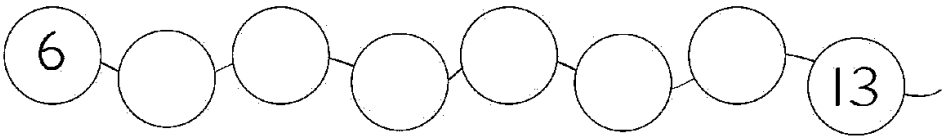

- 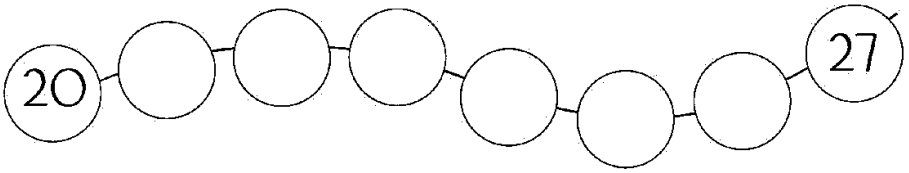

- 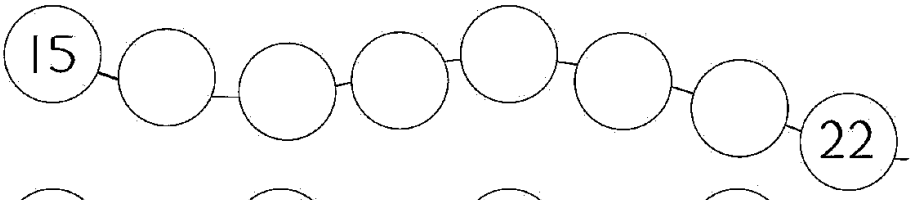

- 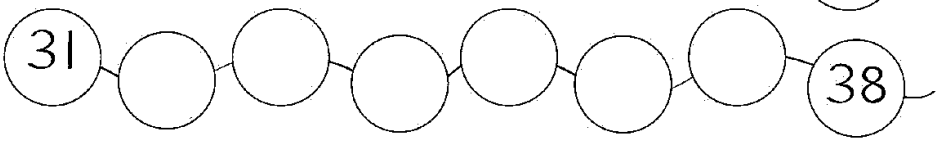

http://monpetitcppasapas.com

4-

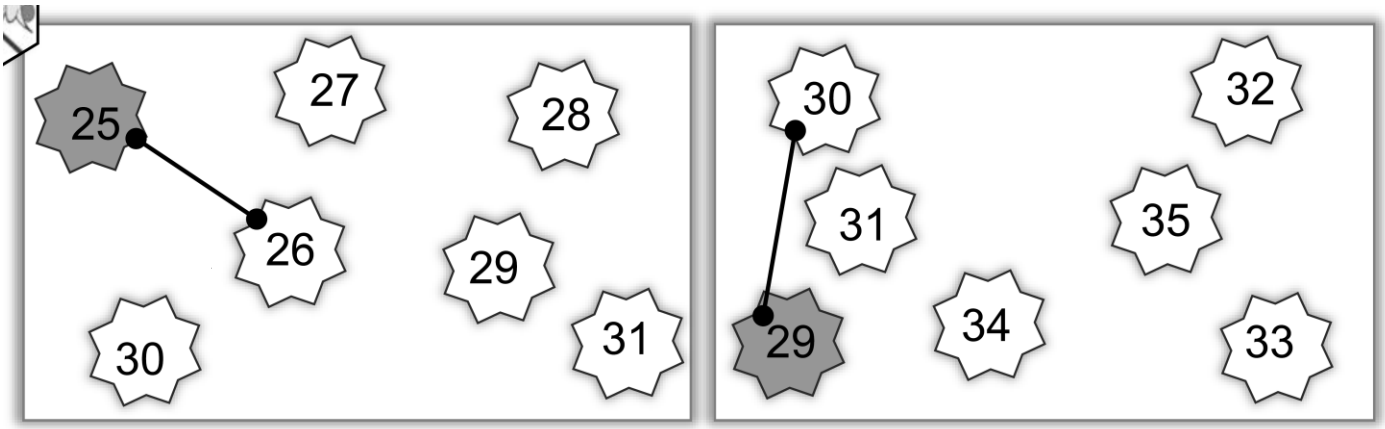

Relie dans l'ordre croissant :

5 -Ecris le signe qui convient : > < =

30		50
70		70
60		10
20		80

45		92
33		33
58		12
43		67

6- Colorie d'une même couleur les étiquettes contenant le même nombre :

33	quatorze	10 + 10 + 4
24	trente-trois	10 + 10 + 3
16	vingt-quatre	7 + 7
14	vingt-trois	10+10+10+3
23	seize	8 + 8

http://monpetitcpapasapas.com

7-

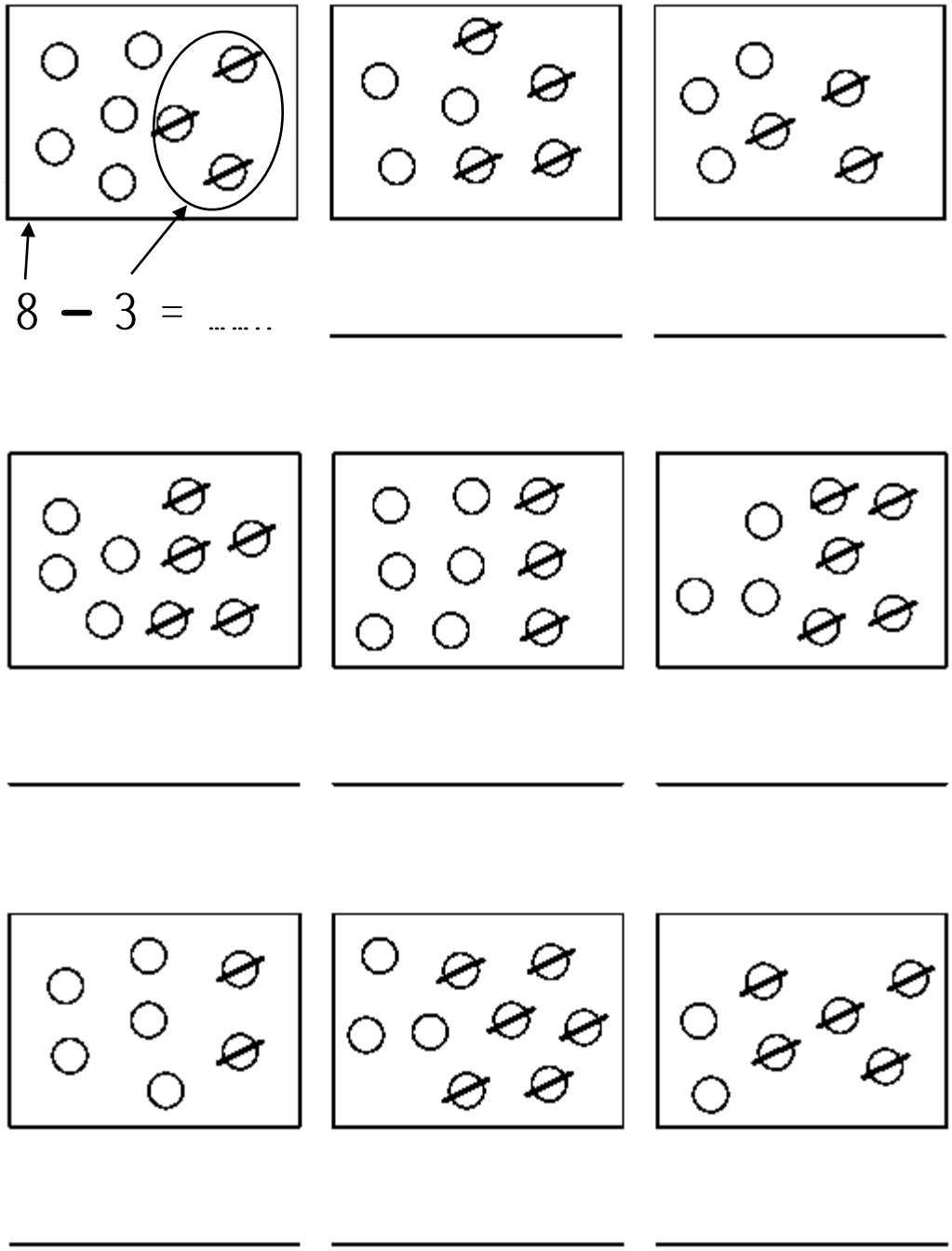

Observe puis transforme en soustraction :

8 – 3 = ……..

8-

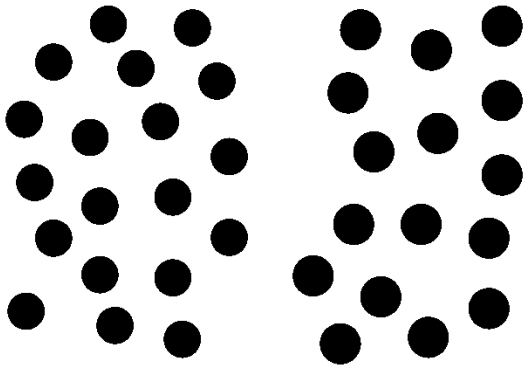

Entoure pour faire de paquets de dix. Combien en trouves-tu ?

D	U

Il y a …… points en tout.

http://monpetitcppasapas.com
http://monpetitcppasapas.com

9-

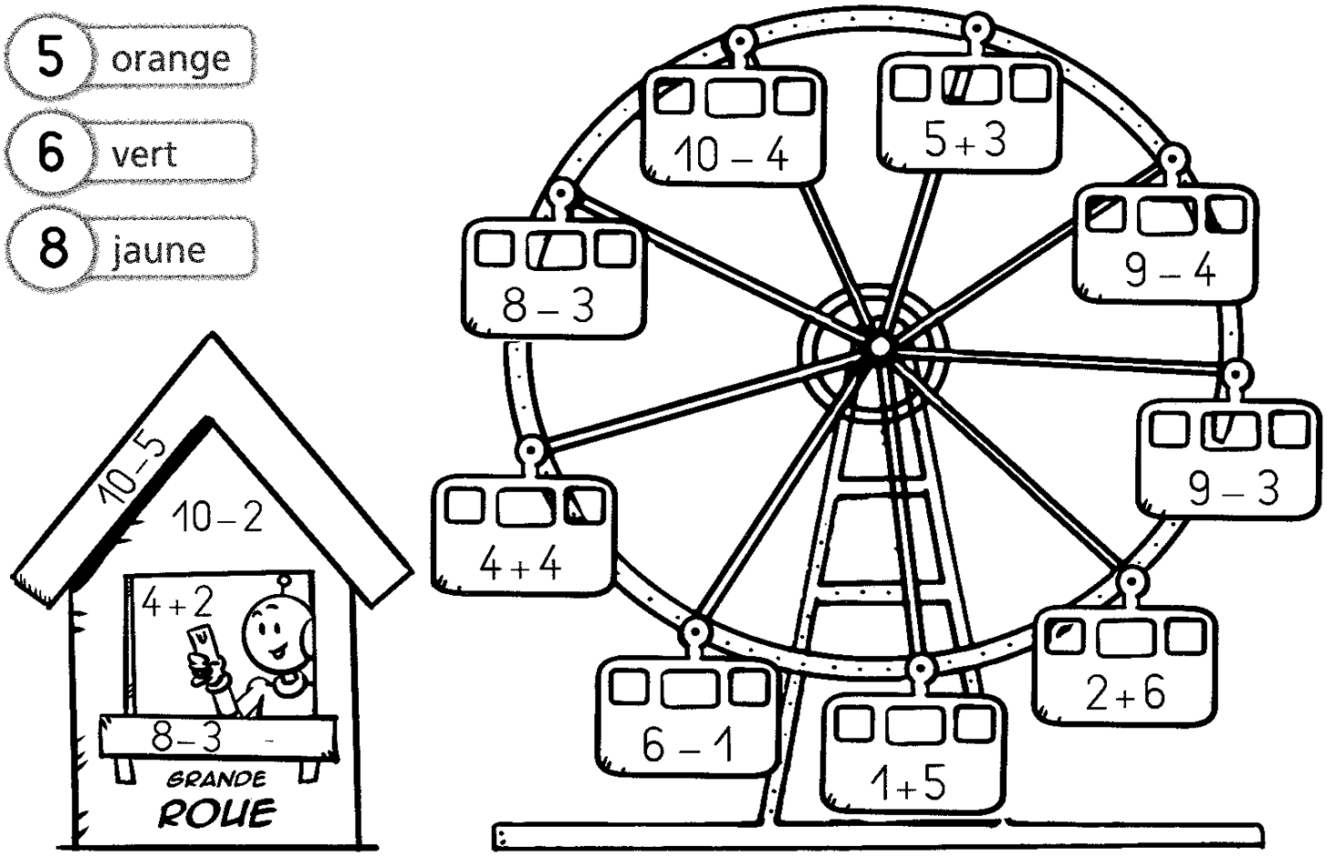

Colorie comme demandé :

10-

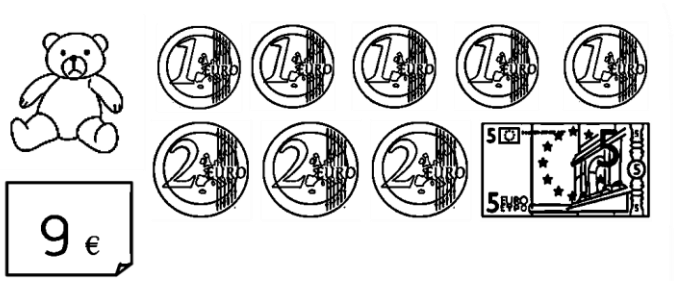

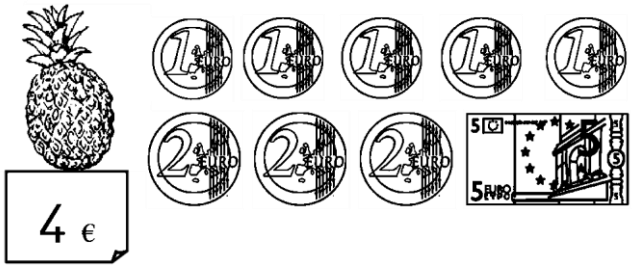

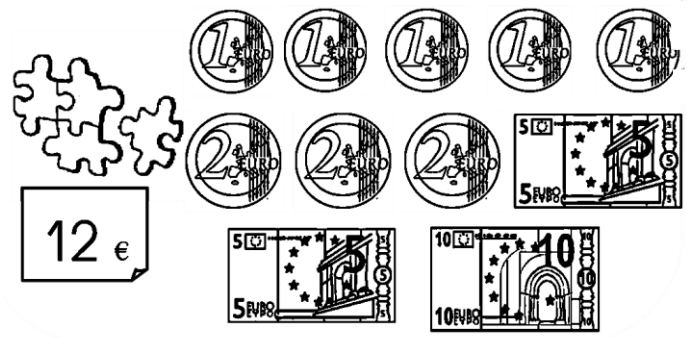

La monnaie :

LOGIQUE

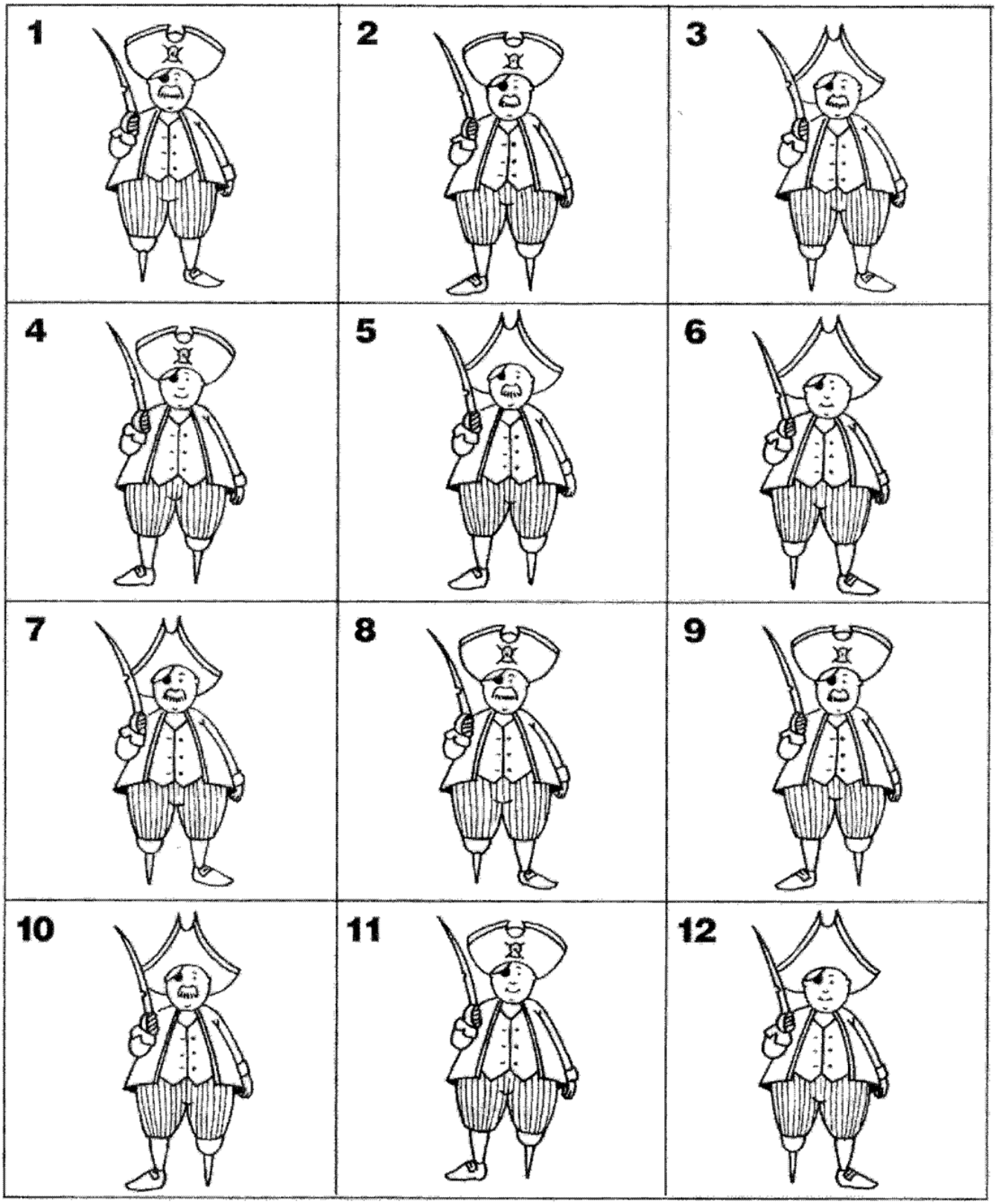

Consigne :

Derrière ces 12 personnages qui se ressemblent beaucoup se cachent 6 paires de vrais jumeaux.
Colorie-les deux par deux de la même manière.