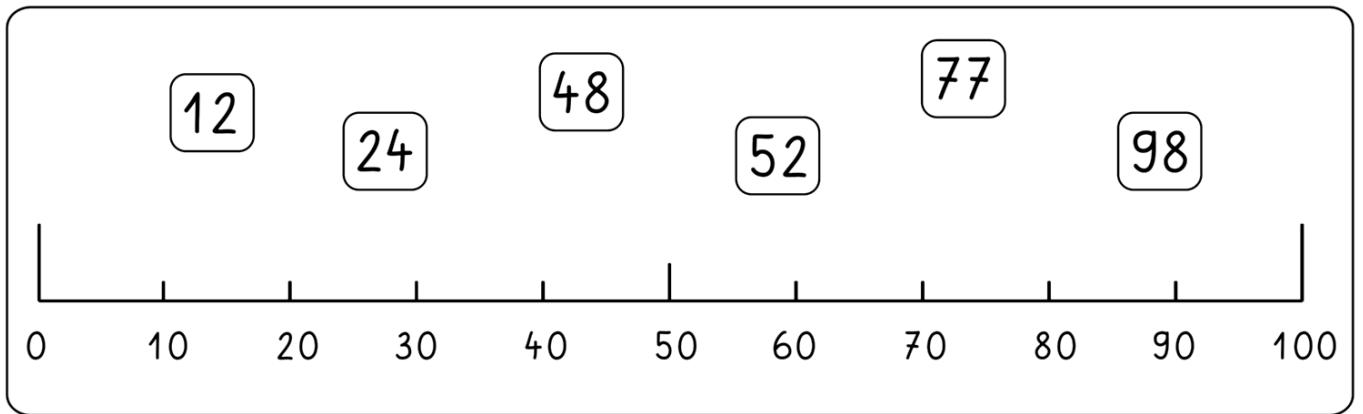


# Numération

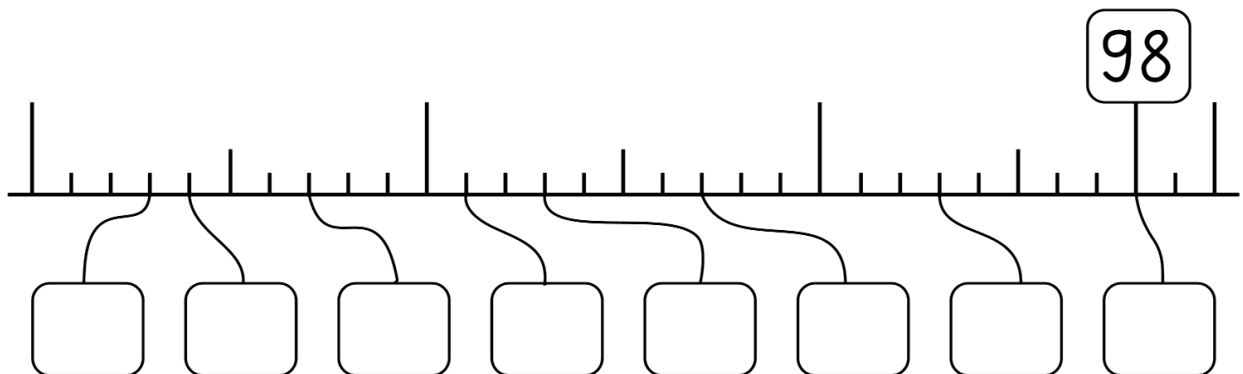
19



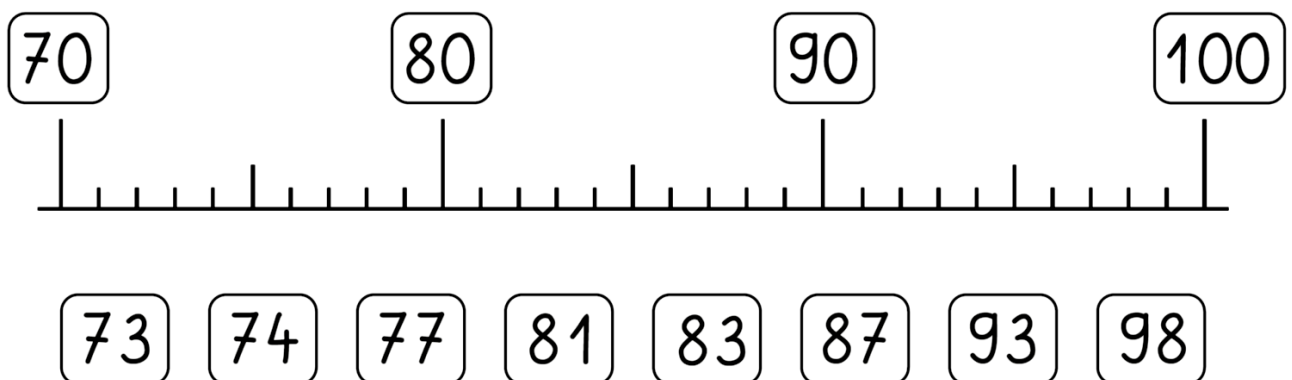
1- Relie :



2 - Complète :



3- Relie :



4- Complète puis écris dans le cercle :

..... dizaines ..... unités.

..... dizaines ..... unités.

..... dizaines ..... unités.

..... dizaines ..... unités.

5- Additions à trous !

$5 + \dots = 8$

$10 + \dots = 17$

$10 + \dots = 12$

$22 + \dots = 26$

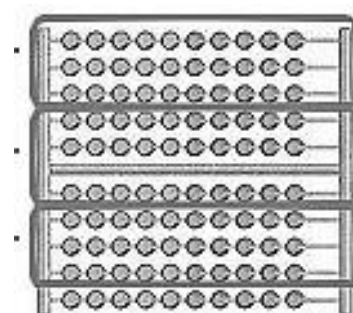

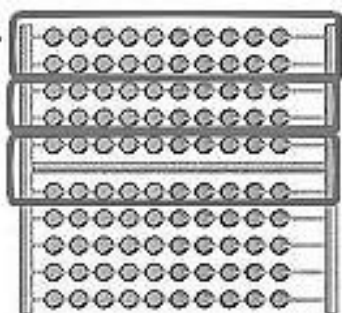
$11 + \dots = 14$

$35 + \dots = 38$

$14 + \dots = 18$

$40 + \dots = 42$

6- Additions de dizaines avec le boulier :




$20 + 20 + 20 = \dots$

$\dots + \dots = \dots$

$\dots + \dots + \dots = \dots$

# 7- Colorie :

- 1 : vert clair 2 : vert foncé 3 : rouge 4 : jaune  
 5 : orange 6 : bleu 7 : marron 8 : violet

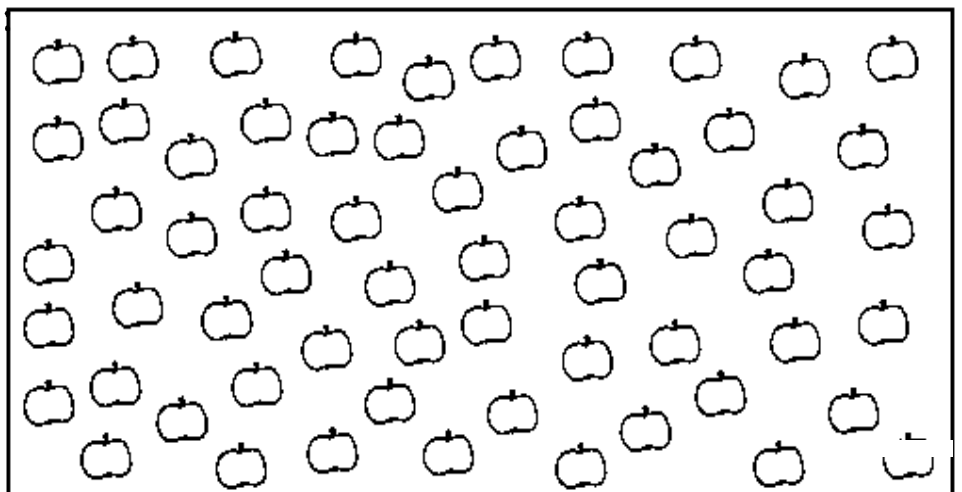


<http://monpetitcopain.com>

# 8- Dizaines-unités

D	U

Il y a .....pommes



# Points à relier

