Numération

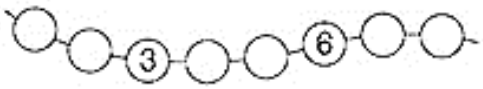

1-

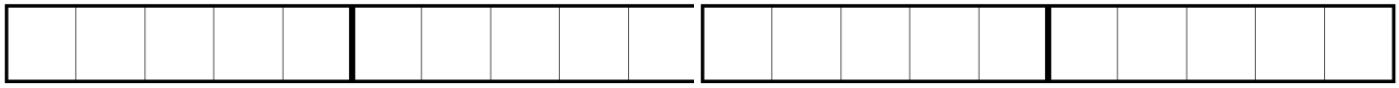

Complète la bande :

4 –

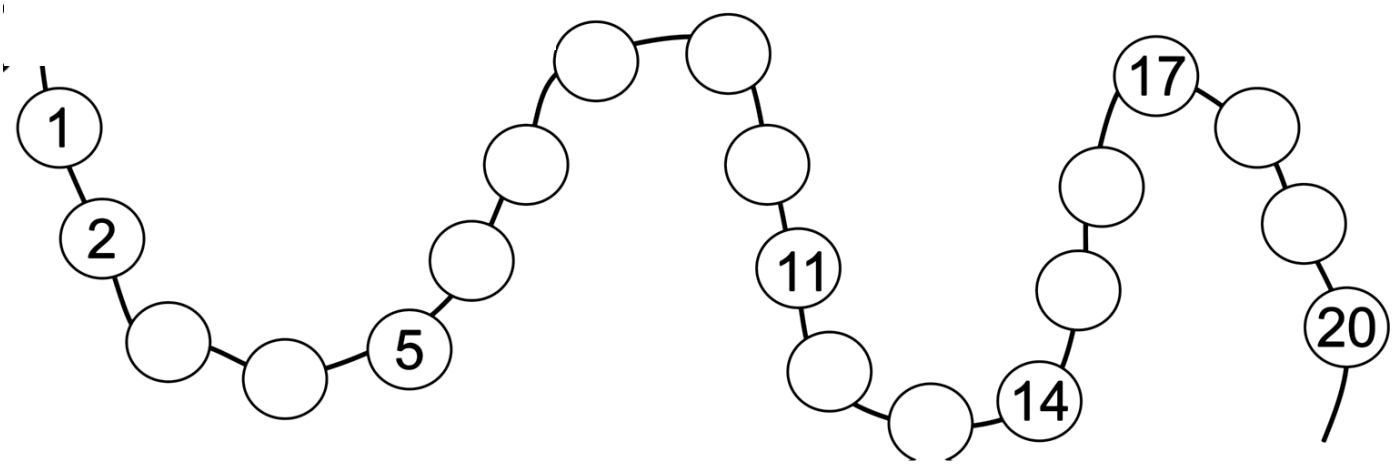

Complète les perles blanches avec les nombres manquants :

2-

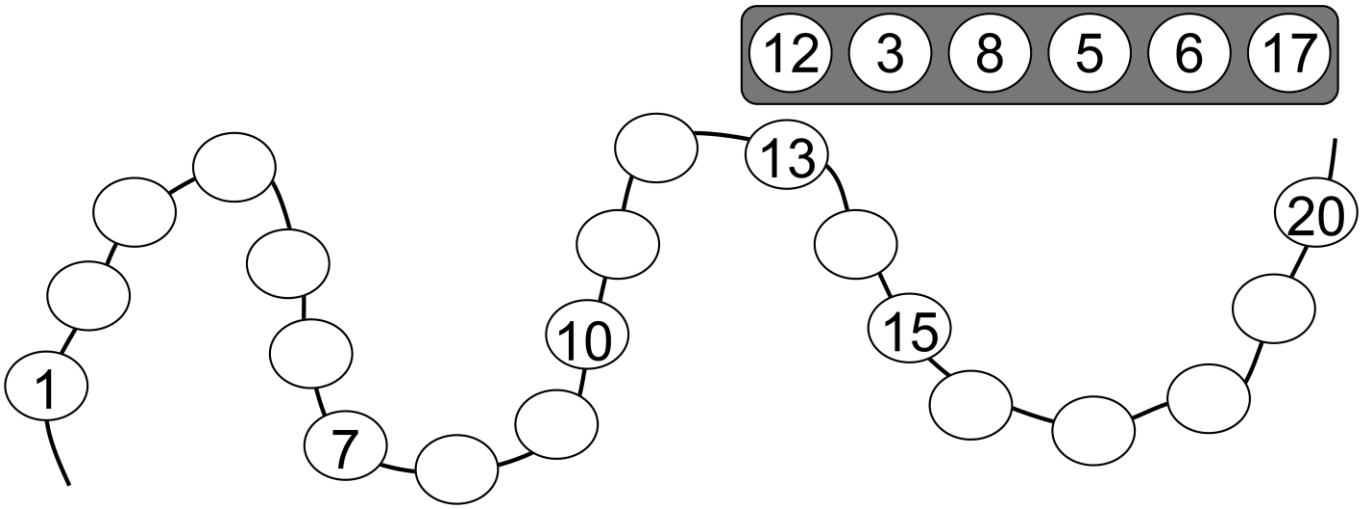

Place les nombres au bon endroit :

http://monpetitcpasapas.com

5–

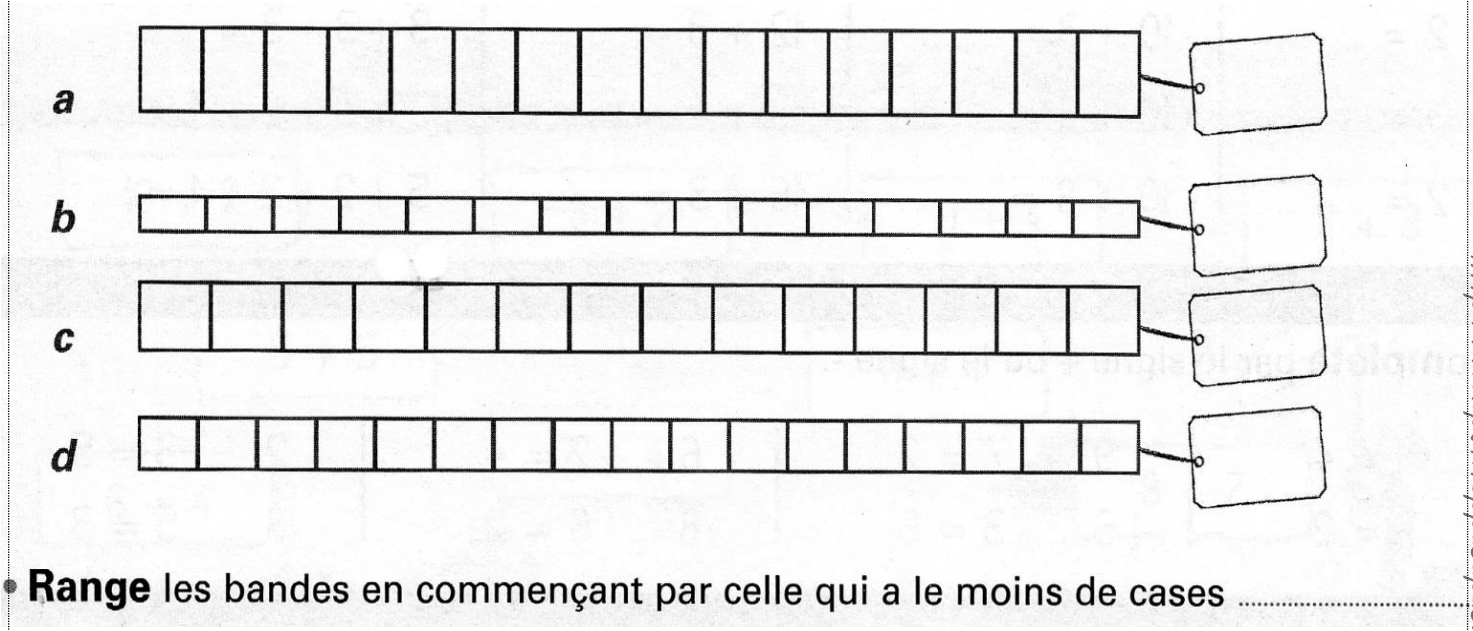

Compte le nombre de cases et écris le résultat à la fin de chaque ligne :

http://monpetitcpapasapas.com

6 – Entoure le nombre le plus petit dans chaque série :

19	27	9

47	32	56

28	52	25

7 -

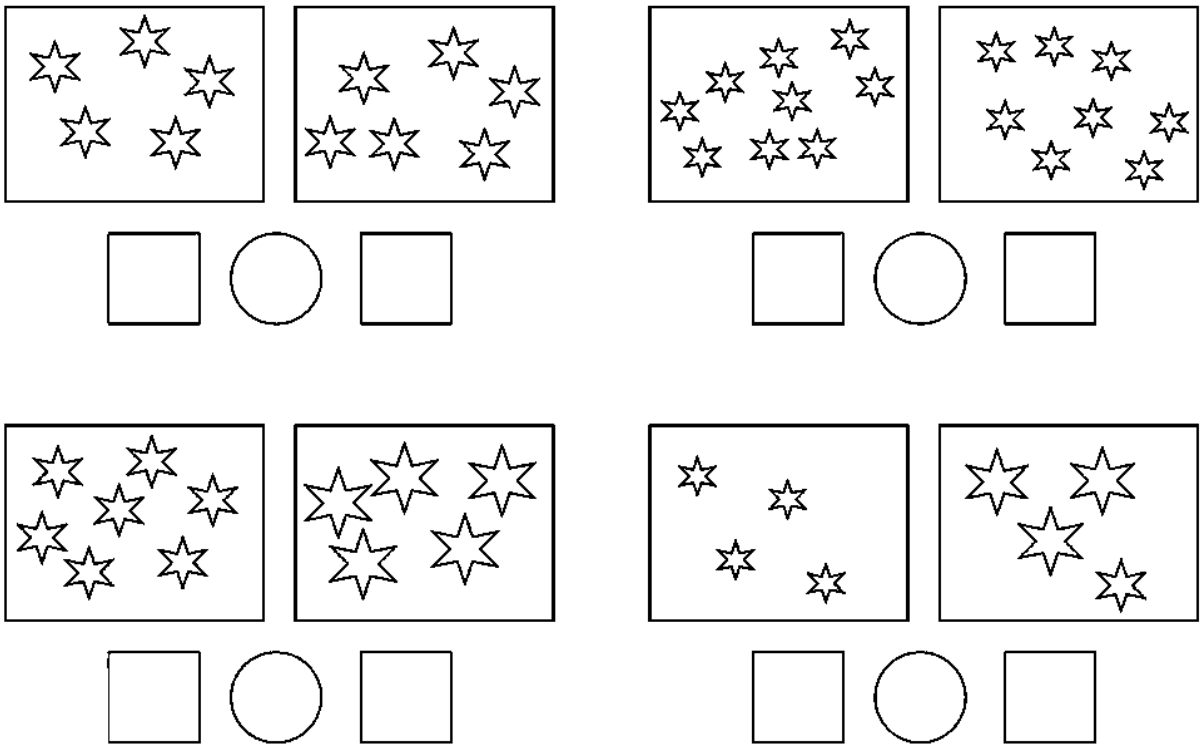

Compare les quantités : = ou < ou > ?

8– Calcule :

1 + 6 = ... 7 + 2 = ... 8 + 1 = ... 1 + 8 = ... 2 + 7 = ...

5 + 1 = ... 1 + 3 = ... 2 + 6 = ... 1 + 7 = ... 1 + 5 = ...

9- Colorie les billes de trois couleurs différentes puis calcule :

5 + 3 + 1 = ...

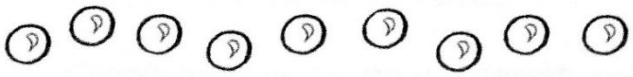

4 + 2 + 4 = ...

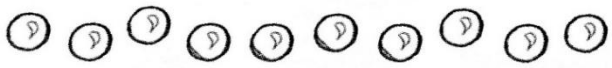

3 + 5 + 3 = ...

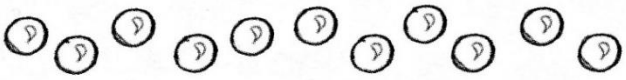

5 + 4 + 3 = ...

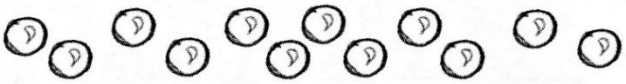

10 - Réfléchis : Les hiboux :

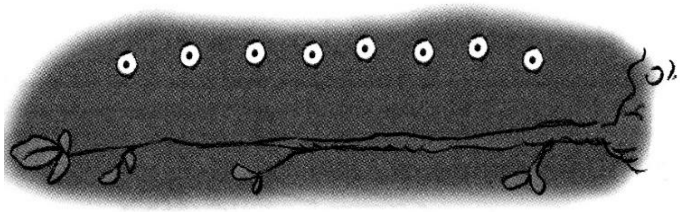

Sur la branche, ... hiboux ne dorment pas.

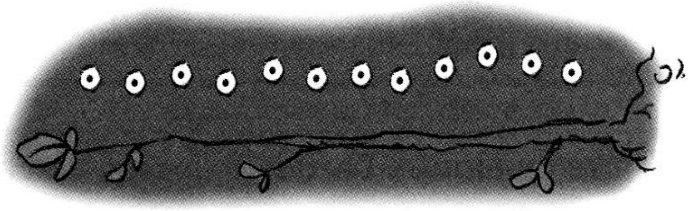

Sur la branche, ... hiboux ne dorment pas.

http://monpetitcpparapas.com

11 -

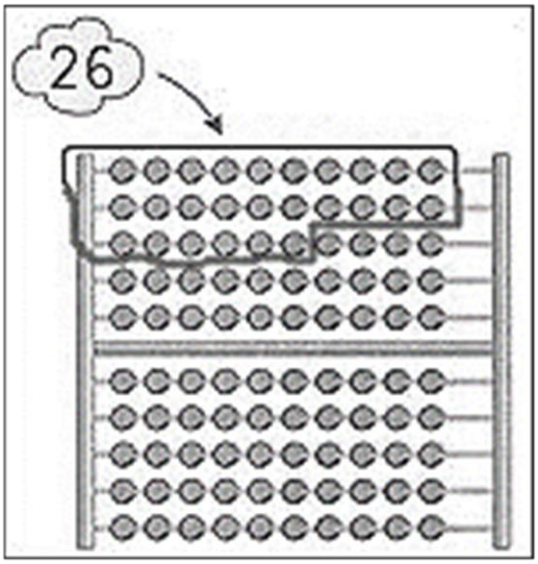

Entoure le nombre de perles souhaité sur le boulier :

26 = 10 + 10 + 6

18

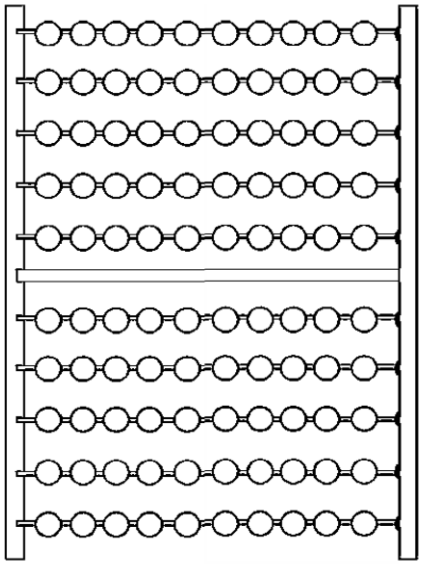

..... = ...

22

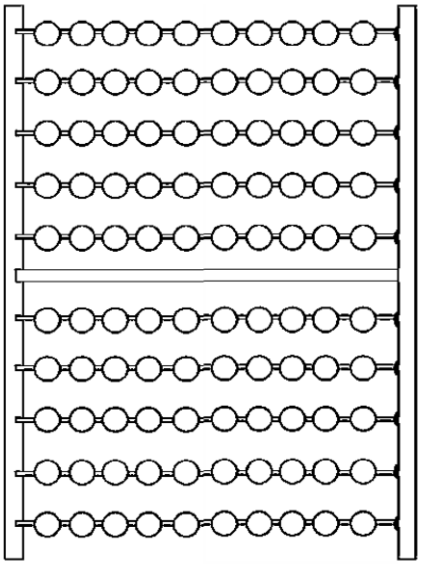

..... = ...

http://monpetitcpasapas.com

Bonus

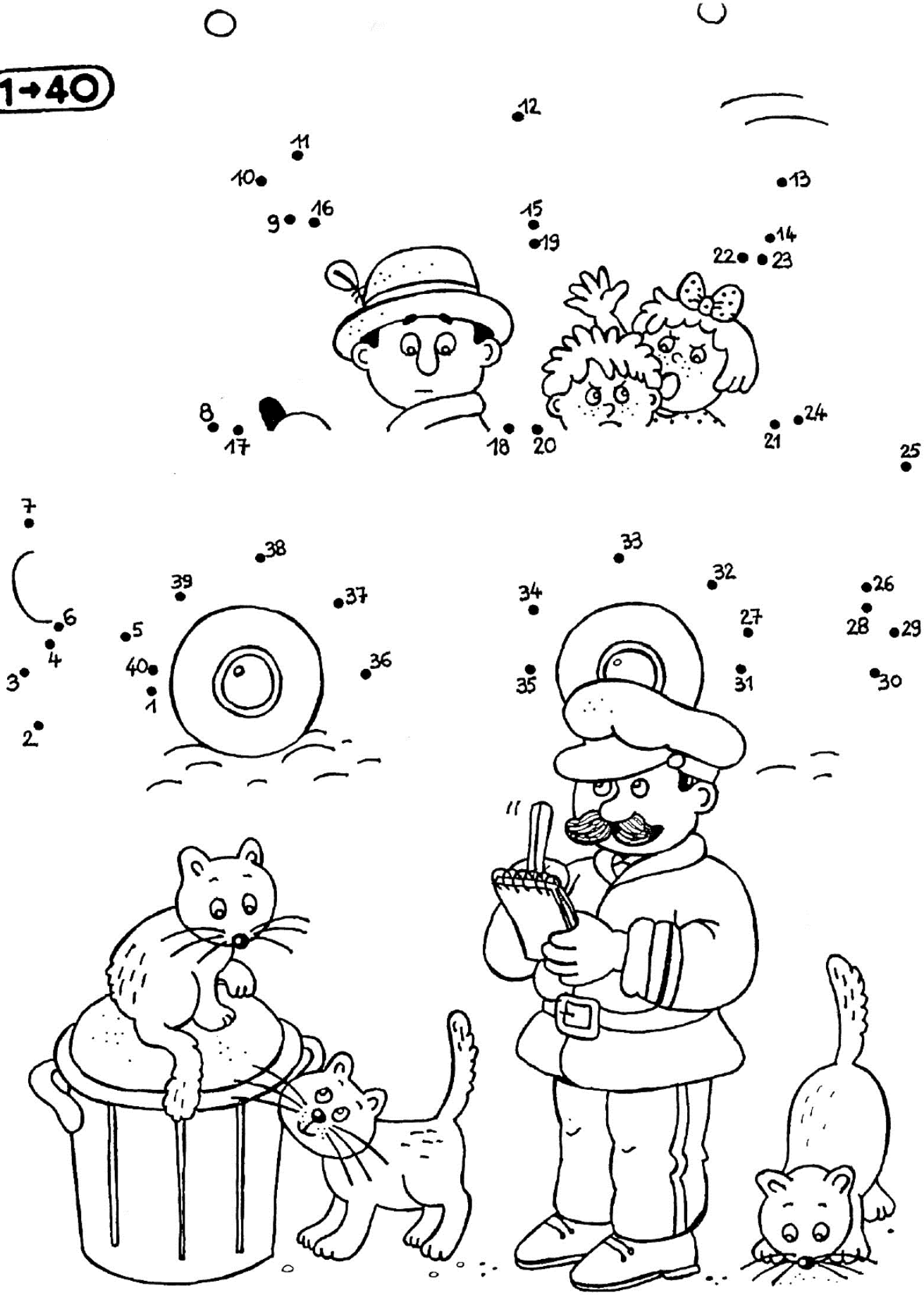

1→40

http://monpetitcpapasapas.com